Name _____

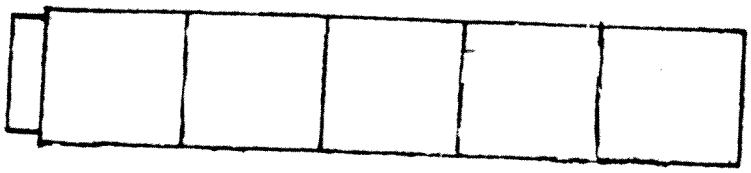

→ 5 − 0 =

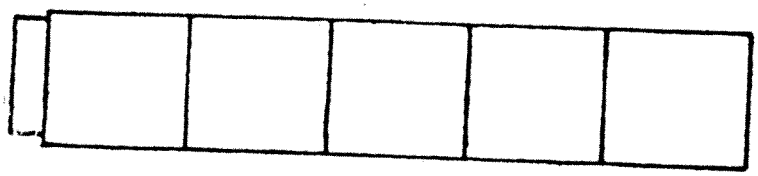

→ 3 − 2 =

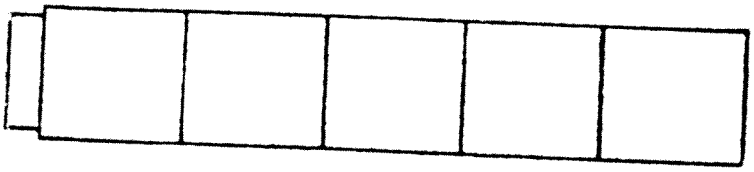

→ 4 − 1 =

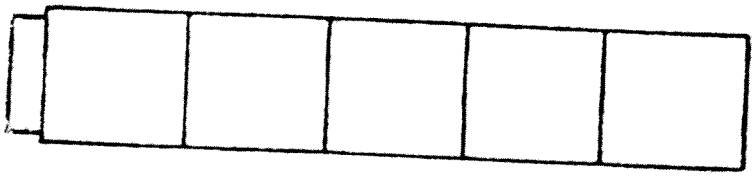

→ 5 − 2 =

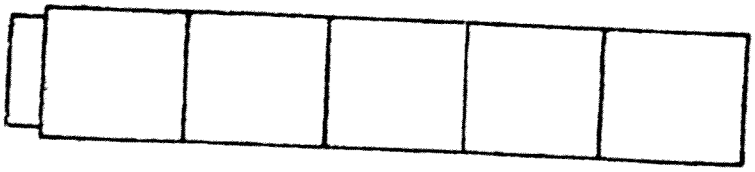

→ 2 − 2 =

6 B

Name _____

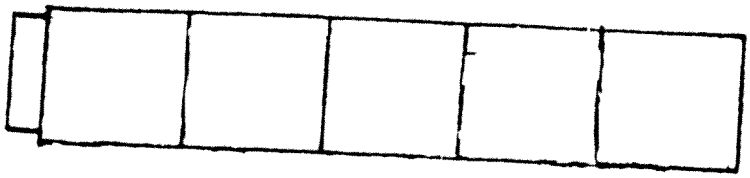

→ $\boxed{3} + \boxed{2} =$

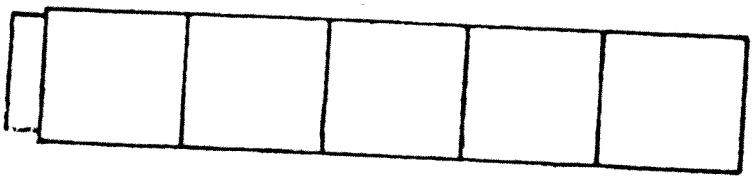

→ $\boxed{0} + \boxed{1} =$

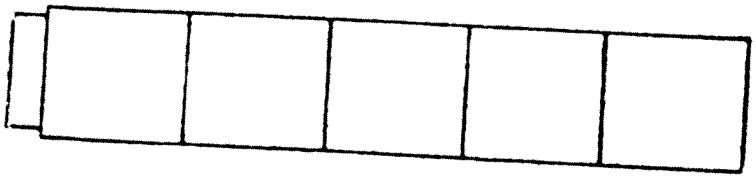

→ $\boxed{1} + \boxed{2} =$

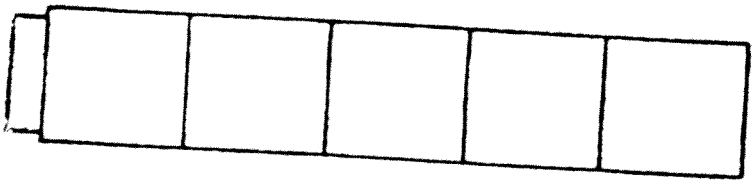

→ $\boxed{2} + \boxed{2} =$

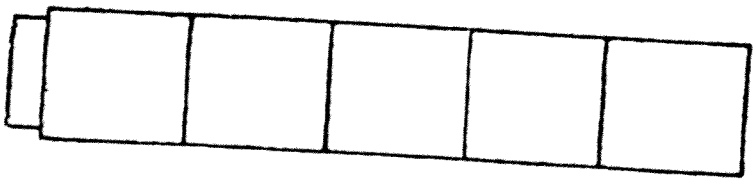

→ $\boxed{4} + \boxed{1} =$

6 B