Name _____

Classifying Triangles Report Card Work Sample

Find the missing angle of each triangle. Give each triangle TWO names: classify it by angles (right, obtuse, or acute) AND classify it by sides (equilateral, scalene, or isosceles). Please put the markers on each side of every triangle to help show the length of each side.

1)

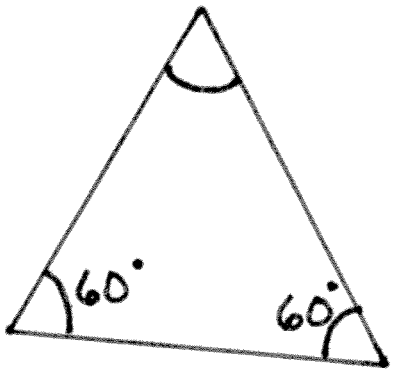

1) _____

2) _____

2)

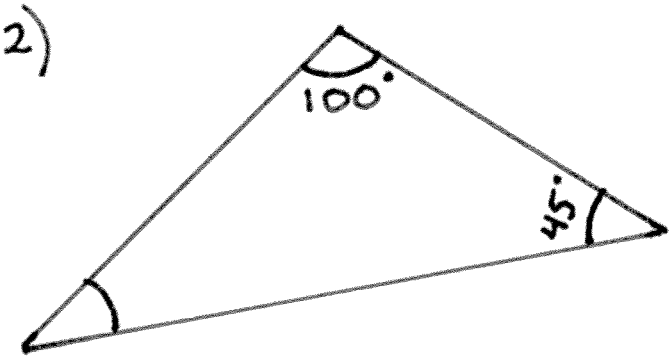

1) _____

2) _____

3)

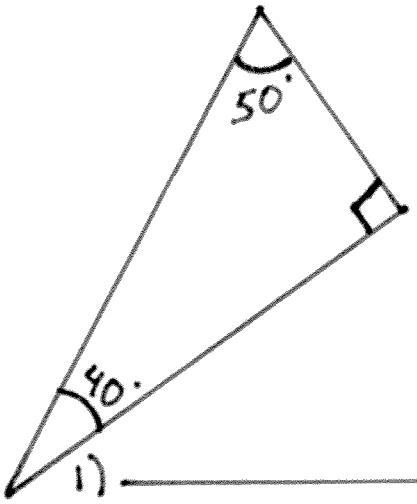

1) _____

2) _____

4)

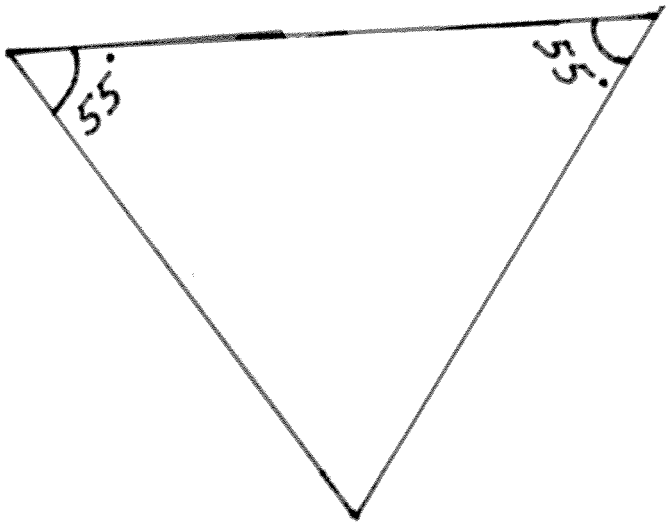

1) _____

2) _____